Birzeit University
Faculty of Engineering
Electrical Engineering Department
Network Analysis I – ENEE 232
First Hour Exam

6 March 2012 **Instructors: Hussein Zeitawi & Ashraf Al-Rimawi** **Time: 60 min**

Student Name: **ID Number:**

Question # 1:

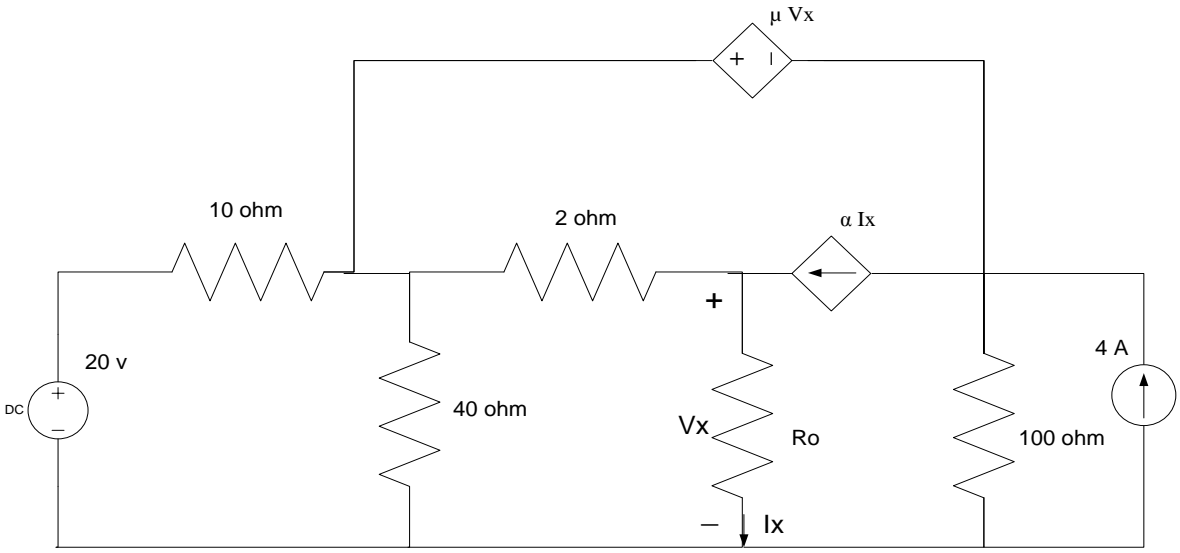

Fig 1

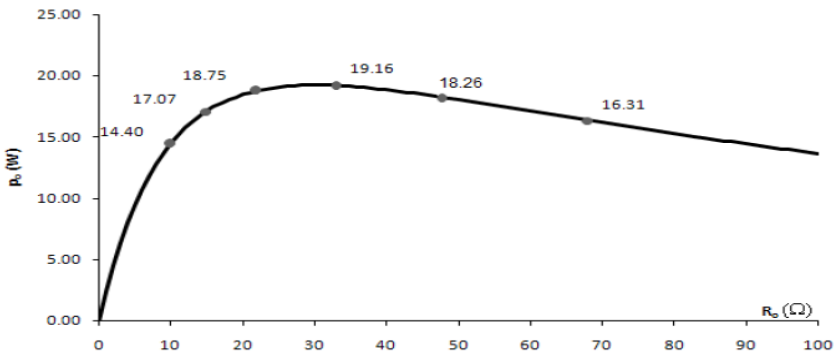

Fig 2

From the circuit shown in figure 1, and Figure 2

a. The value of α constant
b. The value of μ constant

Question # 2:

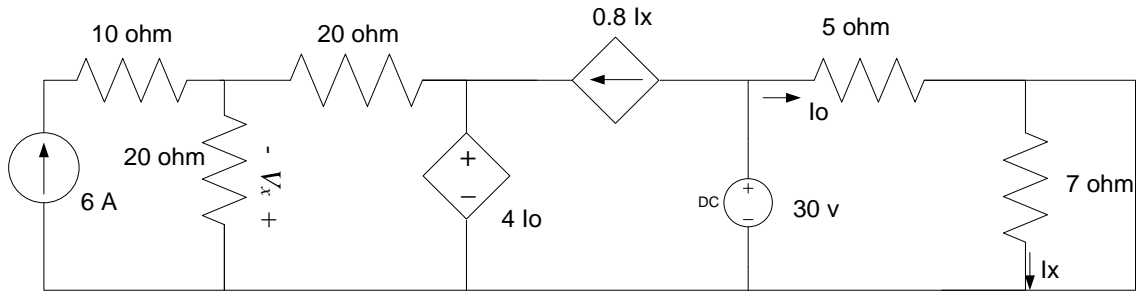

Fig 3

For Circuit shown in figure 3, Use Superposition Technique to find the value of V_x

Question # 4:

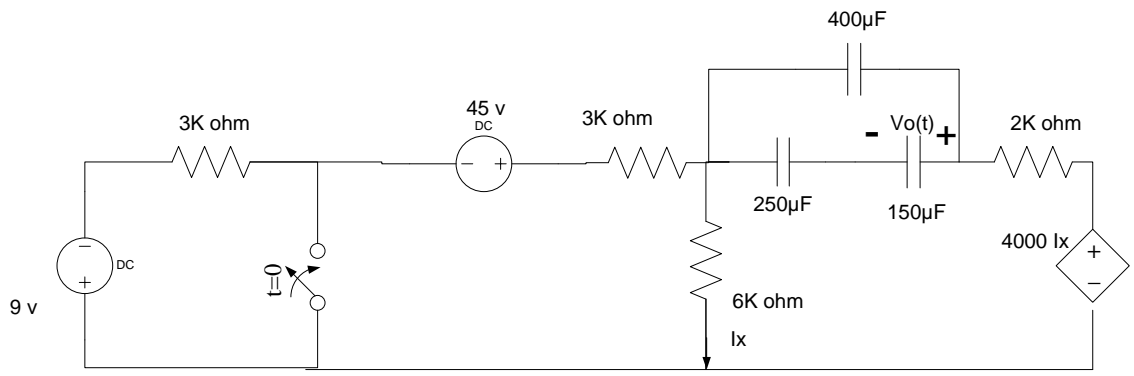

Fig 4

For the circuit shown in Figure 4, Find $V_o(t)$ for $t > 0$.

... With Best Wishes ...